Tour de France Coordinates

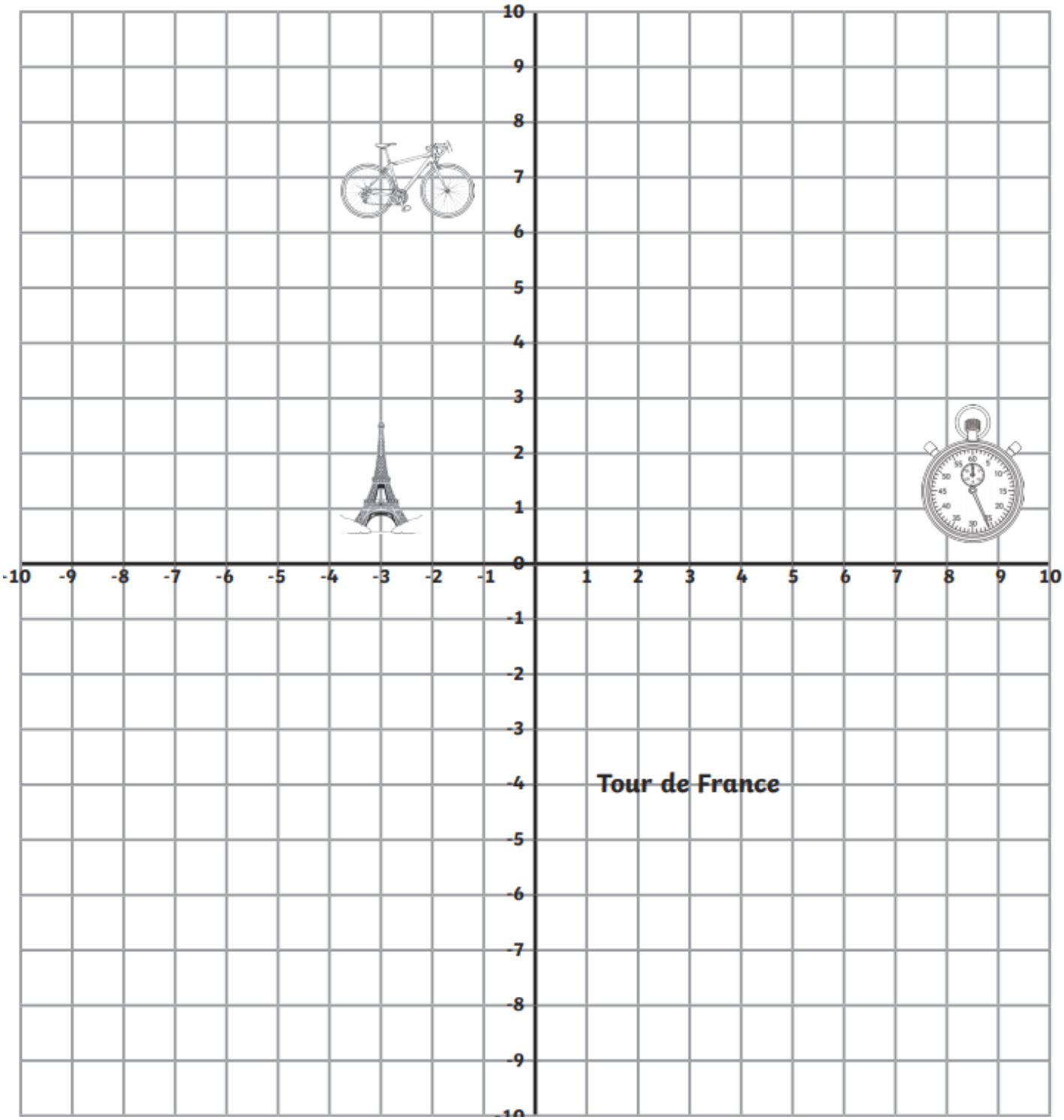

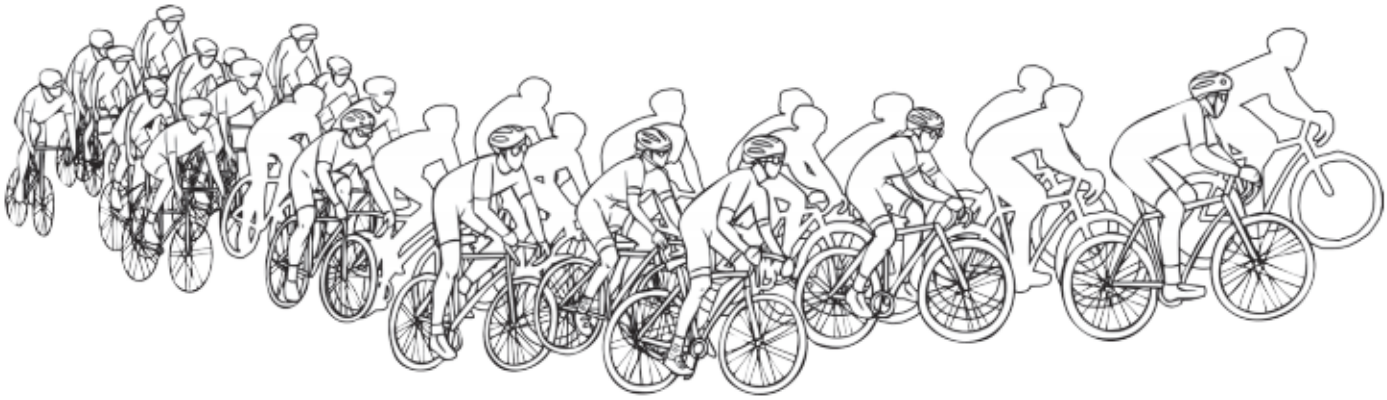

1.

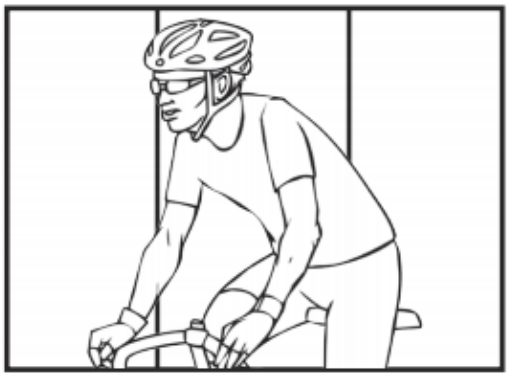

Give the coordinates of the following images:

   a) bike _____

   b) Eiffel Tower _____

   c) stop watch _____

2. Draw a cycling helmet in (2,4), (3,4), (2,3) and (3,3).
3. Draw a water bottle in (-5,-8) and (-5,-9).
4. Draw and colour in the French flag. The four corners of the flag must match the following coordinates: a) (4,-6), b) (10,-6), c) (4,-10) and d) (10,-10).

   Label each corner with the corresponding letter.
5. Look for the phrase 'Tour de France'. Write its coordinates below:

   _____
6. Write the word 'cycling' across the following coordinates: (-9,-2), (-8,-2) and (-7,-2)