Five Minutes To the Hour

1. Underneath each clock, write the time shown in words.

a.

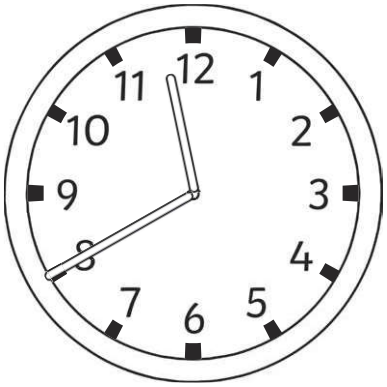

_____ minutes to twelve

b.

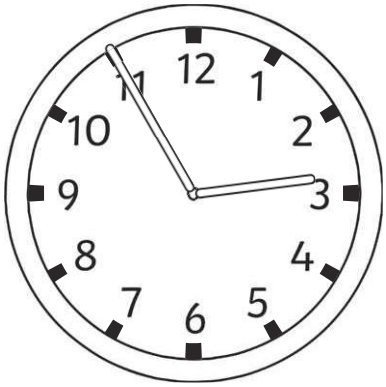

five minutes to _____

c.

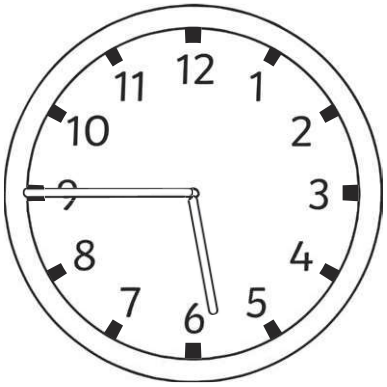

_____ to six

d.

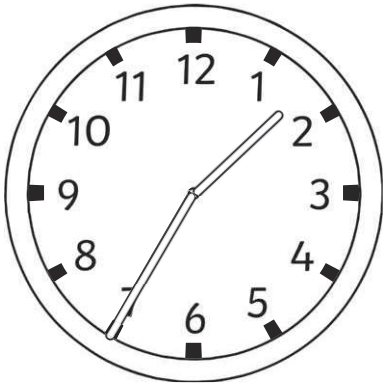

_____ minutes to two

e.

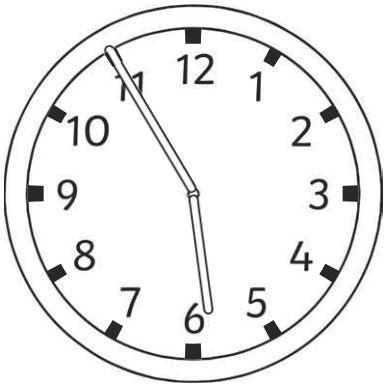

_____ minutes to _____

f.

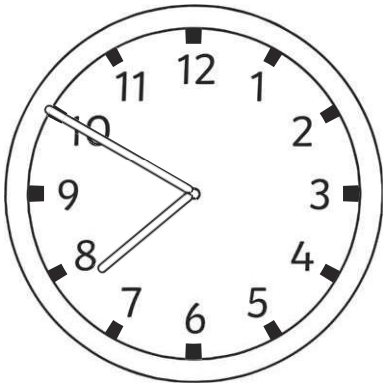

_____ minutes to _____

visit twinkl.com

2. Use a ruler to draw hands on the clock faces to show these times. For some of the questions, the hour hand has been done for you

a.

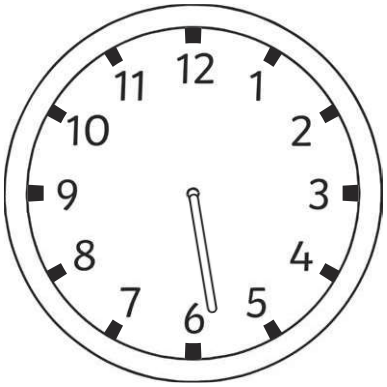

five minutes to six

b.

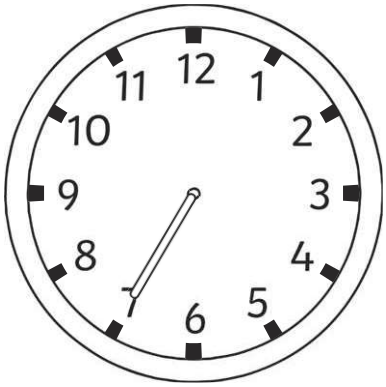

ten minutes to seven

c.

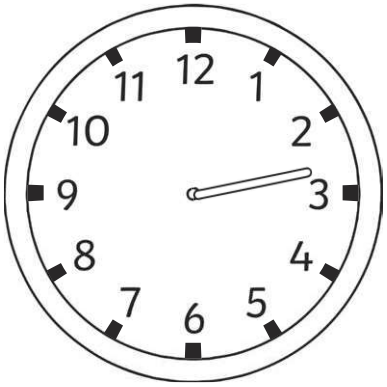

quarter to three

d.

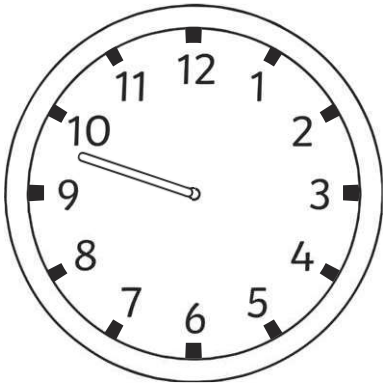

twenty minutes to ten

e.

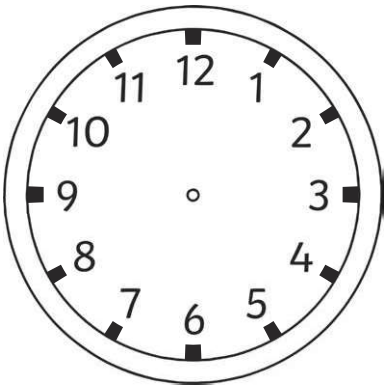

twenty-five minutes to two

f.

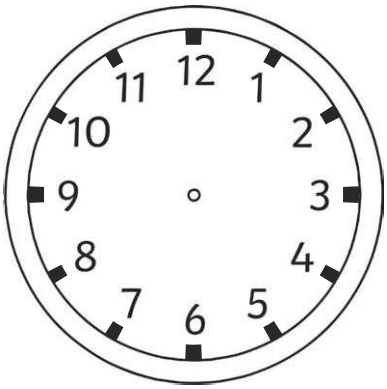

five minutes to twelve

visit twinkl.com